# 2010 AMC 8

Time limit: 40 minutes

Typeset by: LIVE, by Po-Shen Loh
https://live.poshenloh.com/past-contests/amc8/2010

Copyright: Mathematical Association of America. Reproduced with permission.

**1.** At Euclid Middle School the mathematics teachers are Mrs. Germain, Mr. Newton, and Mrs. Young. There are $11$ students in Mrs. Germain's class, $8$ students in Mr. Newton's class, and $9$ students in Mrs. Young's class taking the AMC $8$ this year. How many mathematics students at Euclid Middle School are taking the contest?

A $26$

B $27$

C $28$

D $29$

E $30$

**2.** If $a * b = \dfrac{a \times b}{a + b}$ for $a, b$ positive integers, then what is $5 * 10$?

A $\dfrac{3}{10}$

B $1$

C $2$

D $\dfrac{10}{3}$

E $50$

**3.**

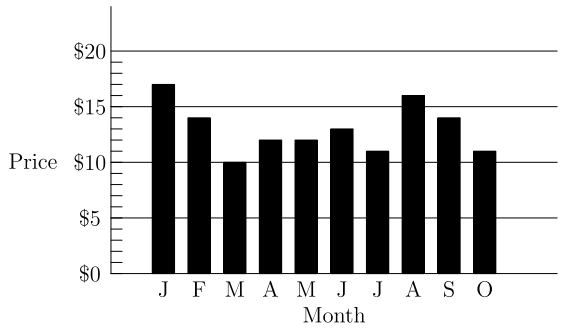

The graph shows the price of five gallons of gasoline during the first ten months of the year. By what percent is the highest price more than the lowest price?

A 50

B 62

C 70

D 89

E 100

**4.** What is the sum of the mean, median, and mode of the numbers $2, 3, 0, 3, 1, 4, 0, 3$?

A 6.5

B 7

C 7.5

D 8.5

E 9

**5.** Alice needs to replace a light bulb located $10$ centimeters below the ceiling in her kitchen. The ceiling is $2.4$ meters above the floor. Alice is $1.5$ meters tall and can reach $46$ centimeters above the top of her head. Standing on a stool, she can just reach the light bulb. What is the height of the stool, in centimeters?

A $32$

B $34$

C $36$

D $38$

E $40$

**6.** Which of the following figures has the greatest number of lines of symmetry?

A equilateral triangle

B non-square rhombus

C non-square rectangle

D isosceles trapezoid

E square

**7.** Using only pennies, nickels, dimes, and quarters, what is the smallest number of coins Freddie would need so he could pay any amount of money less than a dollar?

A $6$

B $10$

C $15$

D $25$

E $99$

**8.** As Emily is riding her bicycle on a long straight road, she spots Emerson skating in the same direction $1/2$ mile in front of her. After she passes him, she can see him in her rear mirror until he is $1/2$ mile behind her. Emily rides at a constant rate of $12$ miles per hour, and Emerson skates at a constant rate of $8$ miles per hour. For how many minutes can Emily see Emerson?

A $6$

B $8$

C $12$

D $15$

E $16$

**9.** Ryan got $80\%$ of the problems correct on a $25$-problem test, $90\%$ on a $40$-problem test, and $70\%$ on a $10$-problem test. What percent of all the problems did Ryan answer correctly?

A $64$

B $75$

C $80$

D $84$

E $86$

**10.** Six pepperoni circles will exactly fit across the diameter of a $12$-inch pizza when placed. If a total of $24$ circles of pepperoni are placed on this pizza without overlap, what fraction of the pizza is covered by pepperoni?

A $\frac{1}{2}$

B $\frac{2}{3}$

C $\frac{3}{4}$

D $\frac{5}{6}$

E $\frac{7}{8}$

**11.** The top of one tree is $16$ feet higher than the top of another tree. The heights of the two trees are in the ratio $3:4$. In feet, how tall is the taller tree?

A $48$

B $64$

C $80$

D $96$

E $112$

**12.** Of the $500$ balls in a large bag, $80\%$ are red and the rest are blue. How many of the red balls must be removed so that $75\%$ of the remaining balls are red?

A $25$

B $50$

C $75$

D $100$

E $150$

**13.** The lengths of the sides of a triangle in inches are three consecutive integers. The length of the shortest side is $30\%$ of the perimeter. What is the length of the longest side?

A $7$

B $8$

C $9$

D $10$

E $11$

**14.** What is the sum of the prime factors of $2010$?

A $67$

B $75$

C $77$

D $201$

E $210$

**15.** A jar contains $5$ different colors of gumdrops. $30\%$ are blue, $20\%$ are brown, $15\%$ are red, $10\%$ are yellow, and the other $30$ gum drops are green. If half of the blue gumdrops are replaced with brown gumdrops, how many gumdrops will be brown?

A $35$

B $36$

C $42$

D $48$

E $64$

**16.** A square and a circle have the same area. What is the ratio of the side length of the square to the radius of the circle?

A $\frac{\sqrt{\pi}}{2}$

B $\sqrt{\pi}$

C $\pi$

D $2\pi$

E $\pi^2$

**17.**

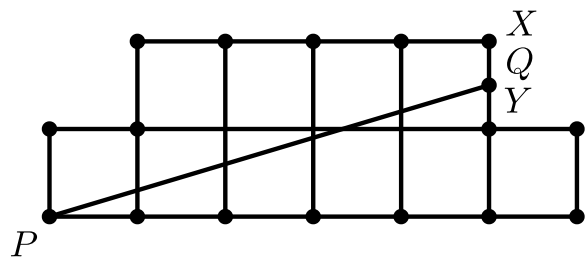

The diagram shows an octagon consisting of $10$ unit squares. The portion below $\overline{PQ}$ is a unit square and a triangle with base $5$. If $\overline{PQ}$ bisects the area of the octagon, what is the ratio $\dfrac{XQ}{QY}$?

A $\dfrac{2}{5}$

B $\dfrac{1}{2}$

C $\dfrac{3}{5}$

D $\dfrac{2}{3}$

E $\dfrac{3}{4}$

**18.**

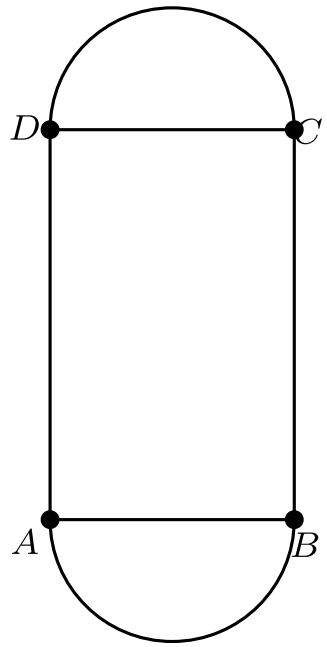

A decorative window is made up of a rectangle with semicircles at either end. The ratio of $AD$ to $AB$ is $3:2$. And $AB$ is 30 inches. What is the ratio of the area of the rectangle to the combined area of the semicircles?

A $2:3$

B $3:2$

C $6:\pi$

D $9:\pi$

E $30:\pi$

**19.**

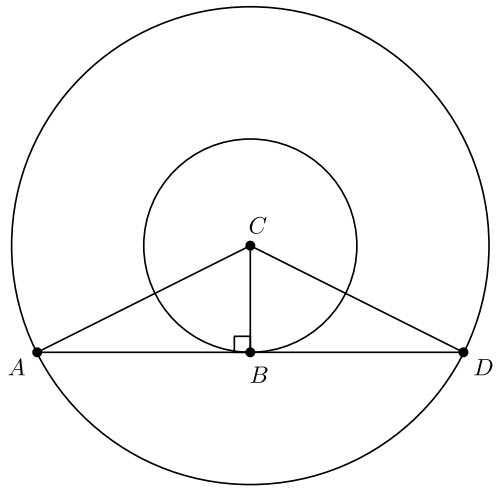

The two circles pictured have the same center $C$. Chord $\overline{AD}$ is tangent to the inner circle at $B$, $AC$ is $10$, and chord $\overline{AD}$ has length $16$. What is the area between the two circles?

A $36\pi$

B $49\pi$

C $64\pi$

D $81\pi$

E $100\pi$

**20.** In a room, $2/5$ of the people are wearing gloves, and $3/4$ of the people are wearing hats. What is the minimum number of people in the room wearing both a hat and a glove?

A $3$

B $5$

C $8$

D $15$

E $20$

**21.** Hui is an avid reader. She bought a copy of the best seller Math is Beautiful. On the first day, Hui read $1/5$ of the pages plus $12$ more, and on the second day she read $1/4$ of the remaining pages plus $15$ pages. On the third day she read $1/3$ of the remaining pages plus $18$ pages. She then realized that there were only $62$ pages left to read, which she read the next day. How many pages are in this book?

A $120$

B $180$

C $240$

D $300$

E $360$

**22.** The hundreds digit of a three-digit number is $2$ more than the units digit. The digits of the three-digit number are reversed, and the result is subtracted from the original three-digit number. What is the units digit of the result?

A $0$

B $2$

C $4$

D $6$

E $8$

**23.**

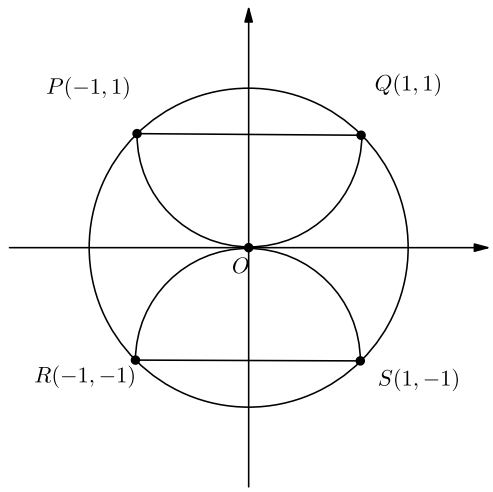

Semicircles $POQ$ and $ROS$ pass through the center $O$. What is the ratio of the combined areas of the two semicircles to the area of circle $O$?

A $\dfrac{\sqrt{2}}{4}$

B $\dfrac{1}{2}$

C $\dfrac{2}{\pi}$

D $\dfrac{2}{3}$

E $\dfrac{\sqrt{2}}{2}$

**24.** What is the correct ordering of the three numbers, $10^8$, $5^{12}$, and $2^{24}$?

A $2^{24} < 10^8 < 5^{12}$

B $2^{24} < 5^{12} < 10^8$

C $5^{12} < 2^{24} < 10^8$

D $10^8 < 5^{12} < 2^{24}$

E $10^8 < 2^{24} < 5^{12}$

**25.** Everyday at school, Jo climbs a flight of $6$ stairs. Jo can take the stairs $1$, $2$, or $3$ at a time. For example, Jo could climb $3$, then $1$, then $2$. In how many ways can Jo climb the stairs?

A $13$

B $18$

C $20$

D $22$

E $24$

Solutions: https://live.poshenloh.com/past-contests/amc8/2010/solutions